# EECS 20, First Midterm Exam

February 23, 2001

| | |
|---|---|
| Last name: | First name: |
| Student ID: | Lab user ID: |
| Email: | Lab section: |

**Problem 1.**

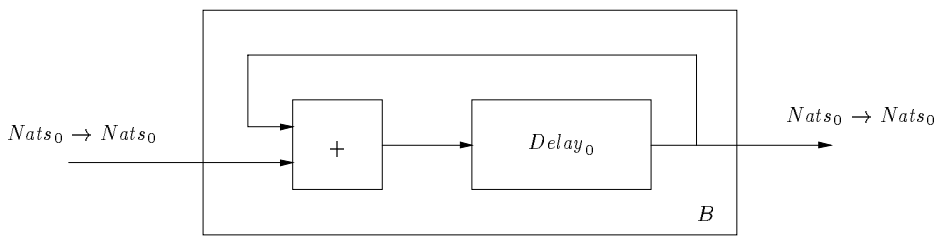

(20 points)

If the first four inputs are 3, 3, 0, 1, what are the first four outputs of $B$?

0, 3, 6, 6

Which of the following terms characterize the system $B$ (answer Yes or No for each):

reactive Yes

discrete-time Yes

memory-free No

causal Yes

finite-state No

deterministic Yes

Complete the following:

$B$: $[Nats_0 \to Nats_0] \to [Nats_0 \to Nats_0]$ such that $\forall\, x \in [Nats_0 \to Nats_0]$, $\forall\, y \in Nats_0$, $(B(x))(y) \;=\; \sum_{0 \le z < y} x(z)$.

**Problem 2.** (30 points)

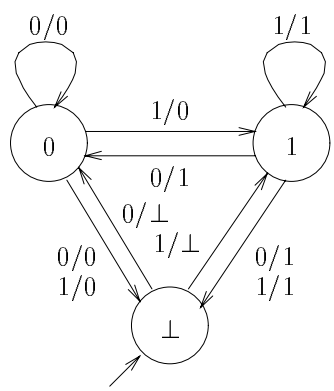

Draw the transition diagram of a state machine that implements the nondeterministic system $A \subseteq [Nats_0 \to Bins] \times [Nats_0 \to Bins_\perp]$ such that $\forall\, x \in [Nats_0 \to Bins]$, $\forall\, y \in [Nats_0 \to Bins_\perp]$, $(x, y) \in A$ iff

(1) $y(0) = \perp$;
(2) $\forall\, z \in Nats$, either $y(z) = x(z-1)$ or $y(z) = \perp$; and
(3) $\forall\, z \in Nats$, if $y(z) = \perp$ then $y(z-1) \neq \perp$.

Note that $A$ is a lossy channel with unit delay that never drops two inputs in a row.

States:

| | |
|---|---|
| 0 | previous input was 0 |
| 1 | previous input was 1 |
| $\perp$ | previous input was dropped |

**Problem 3.**

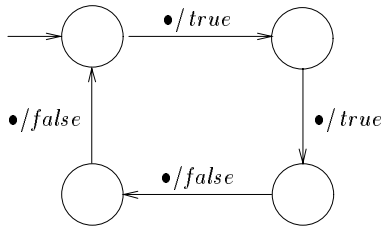

(30 points)

Draw a block diagram consisting of *and*, *or*, *not*, and *Delay* systems to implement the following state machine:

Solution:

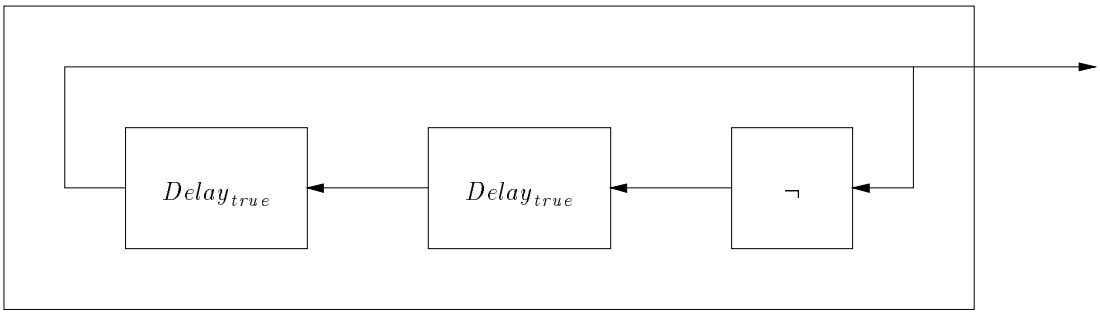

**Problem 4.**

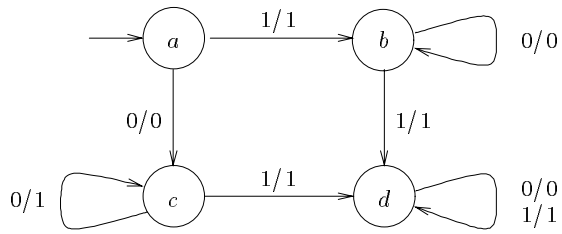

(20 points)

Use minimization to find the transition diagram of the smallest state machine that is equivalent to the following state machine:

Splitting:

$\{\{a, b, c, d\}\}$
$\{\{c\}, \{a, b, d\}\}$
$\{\{c\}, \{a\}, \{b, d\}\}$

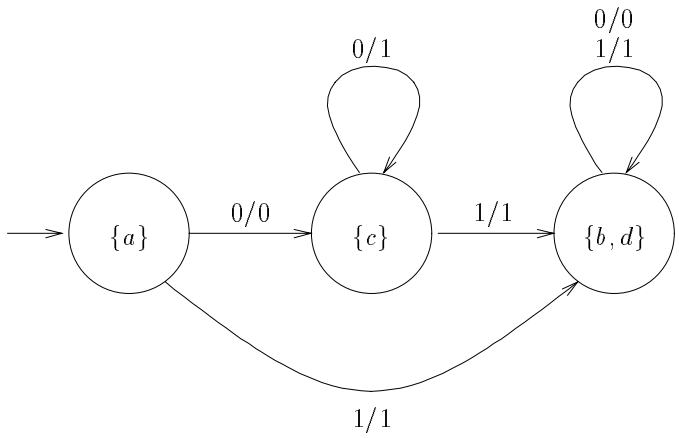