# EECS 42, Spring, 1995
# Midterm #1
# Professor Paul Hagouel

## Problem #1

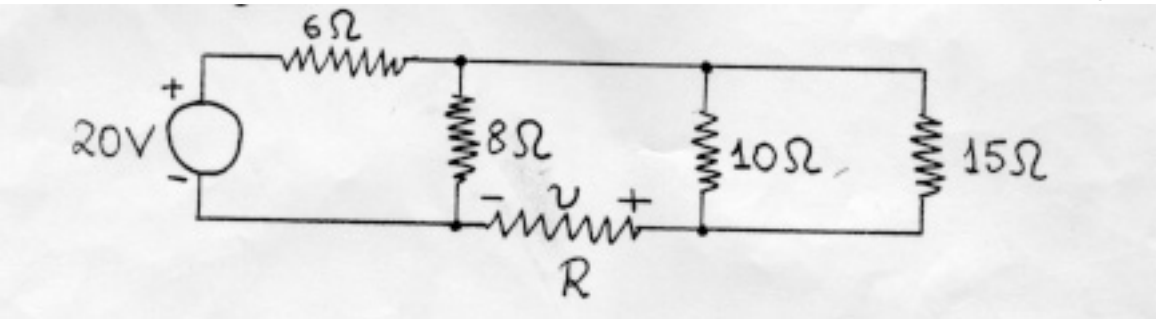

(Resistor circuits): If v = 2 V, find the resistance R of the circuit in the Figure below.

## Problem #2

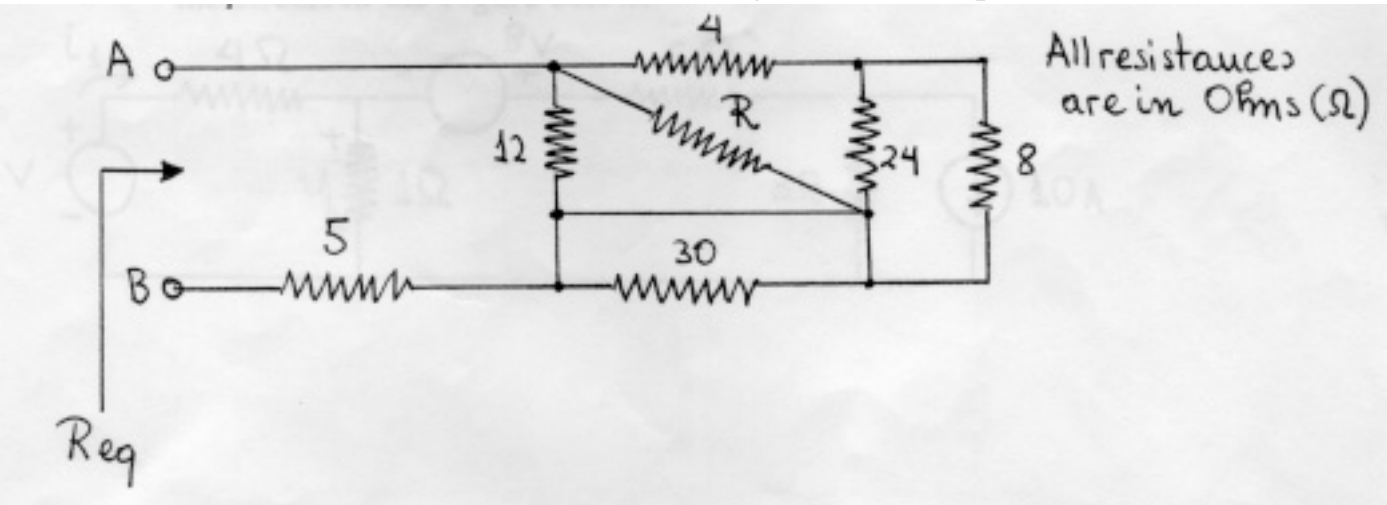

(Resistor combinations): If for the circuit in the Figure below Req = 9 Ohms, find the resistance R.

## Problem #3

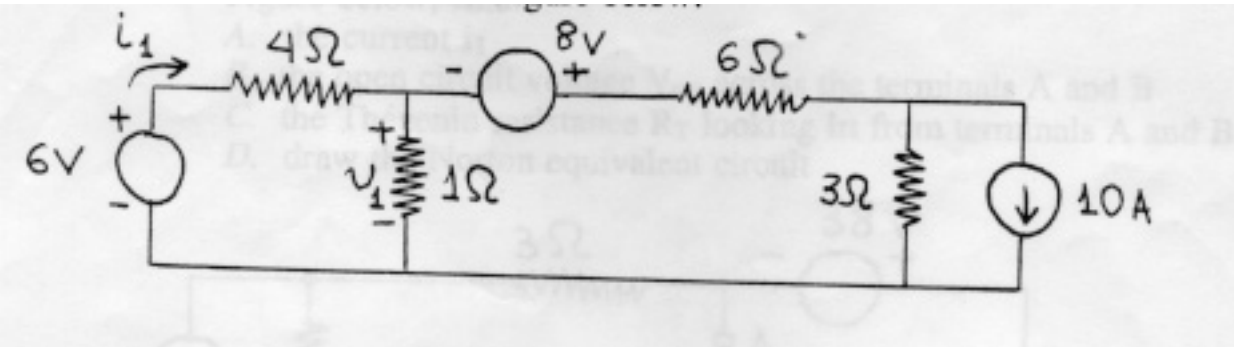

(Mesh analysis, KCL, KVL): Find i1 and v1 using mesh analysis for the circuit in the Figure below.

## Problem #4

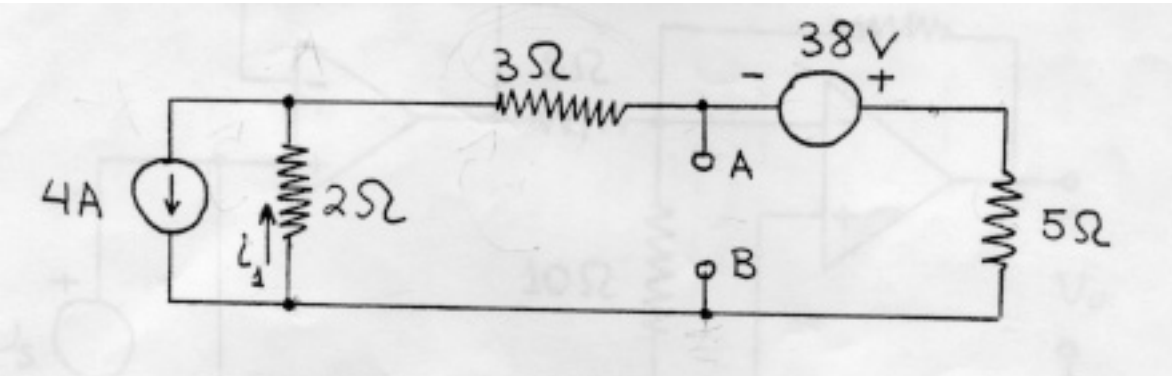

(Thevenin and Norton equivalent circuits): For the circuit in the Figure below, find:
A. the current i1
B. the open circuit voltage V0c across the terminals A and B
C. the Thevenin resistance Rt looking in from terminals A and B
D. draw the Norton equivalent circuit

## Problem #5

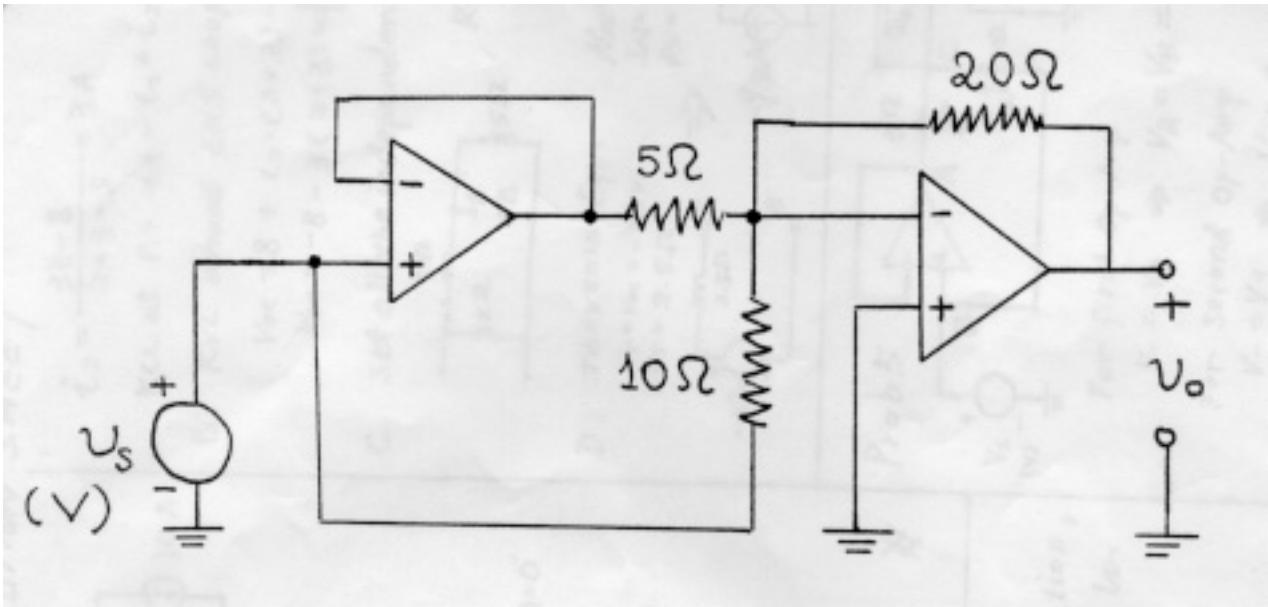

(Operational Amplifiers): Determine V0 for the circuit below when all operational amplifiers are ideal.

**Solutions!**

---

**Posted by HKN (Electrical Engineering and Computer Science Honor Society)**
**University of California at Berkeley**
**If you have any questions about these online exams**
**please contact mailto:examfile@hkn.eecs.berkeley.edu**